CHE 232-1, Spring 2008

Dr. Harris

Name (please print)_____

Student ID #_____

Label the following molecules as aromatic, antiaromatic or nonaromatic.

(5 pts. each = 25 pts)

1)

nonaromatic

2)

antiaromatic

3)

aromatic

4)

aromatic

5)

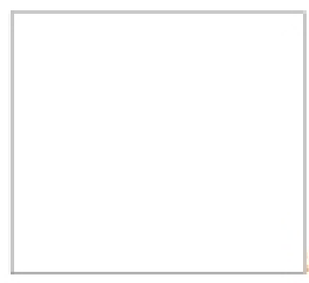
aromatic

Predict the products. (5 pts. each = 25 pts.)

6)

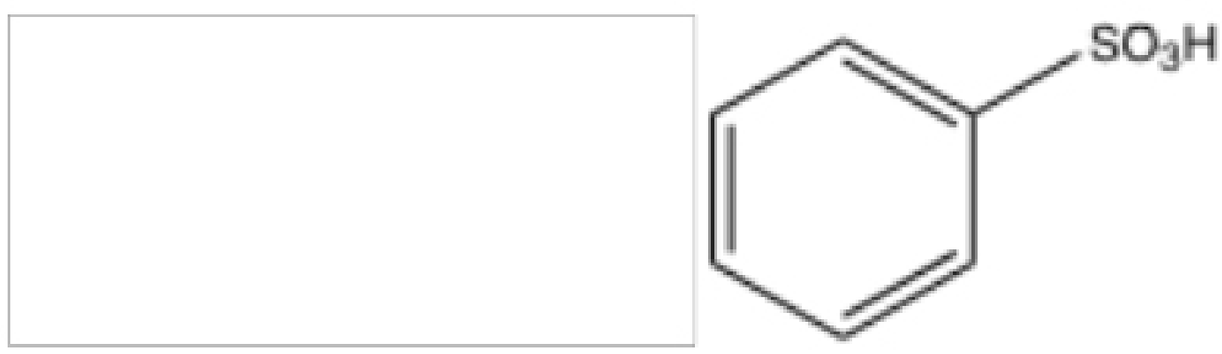

7)

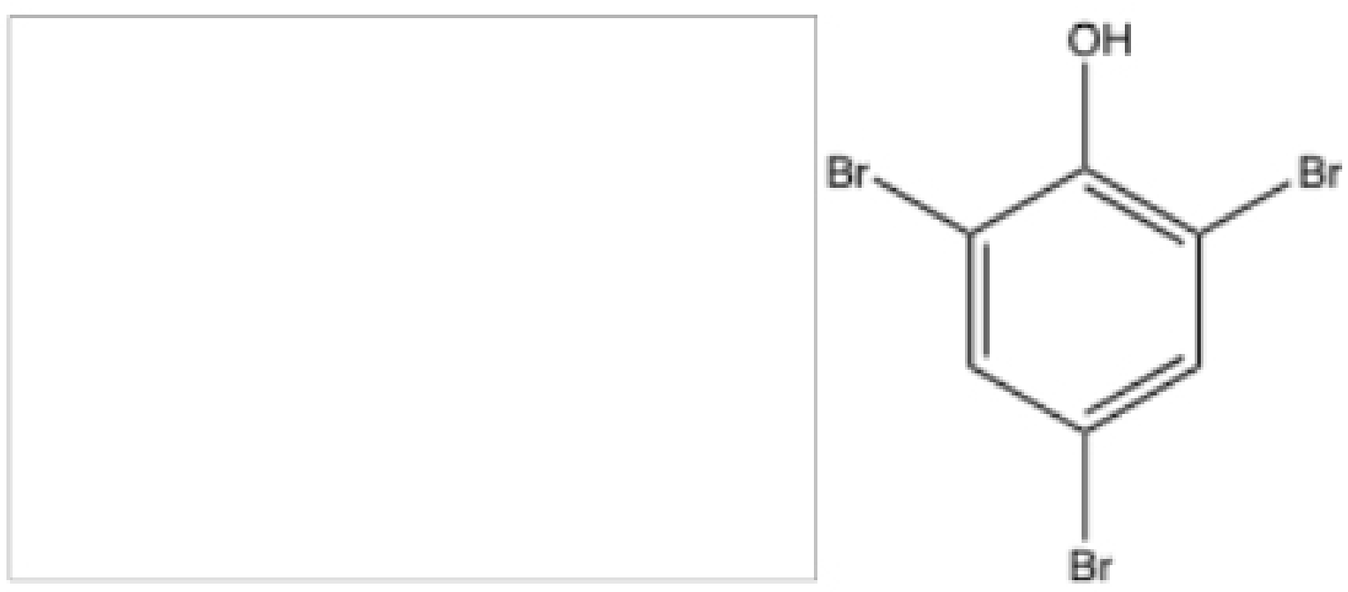