CHM 2212-Organic Chemistry II
April 11, 2002
Recitation #11 (covering material through section 18.2)

Practice quiz

1.

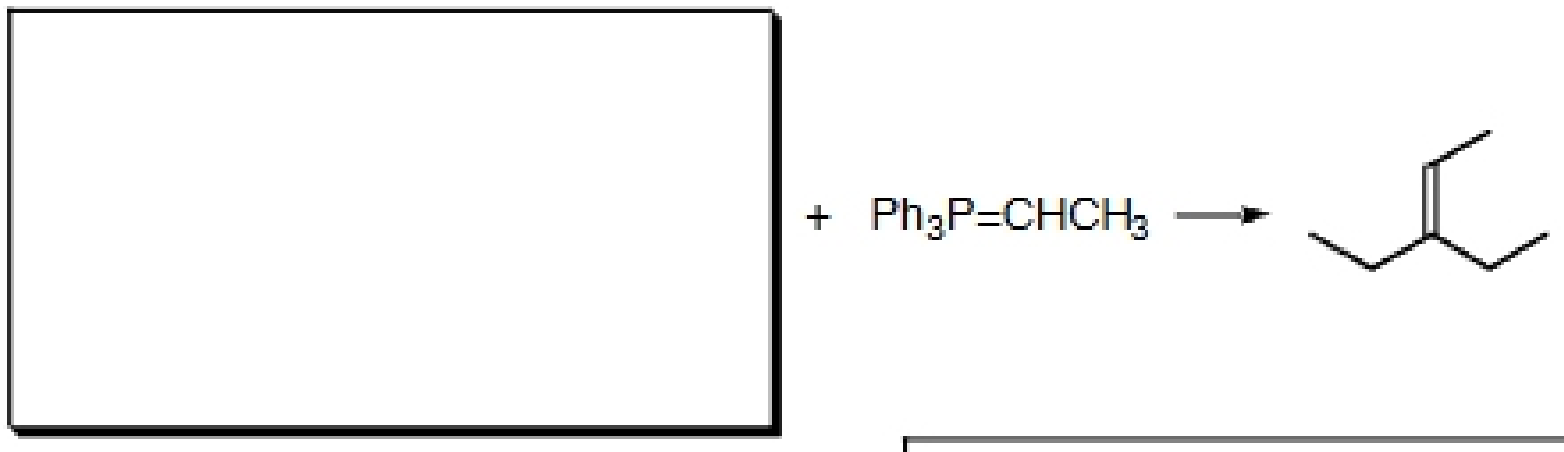

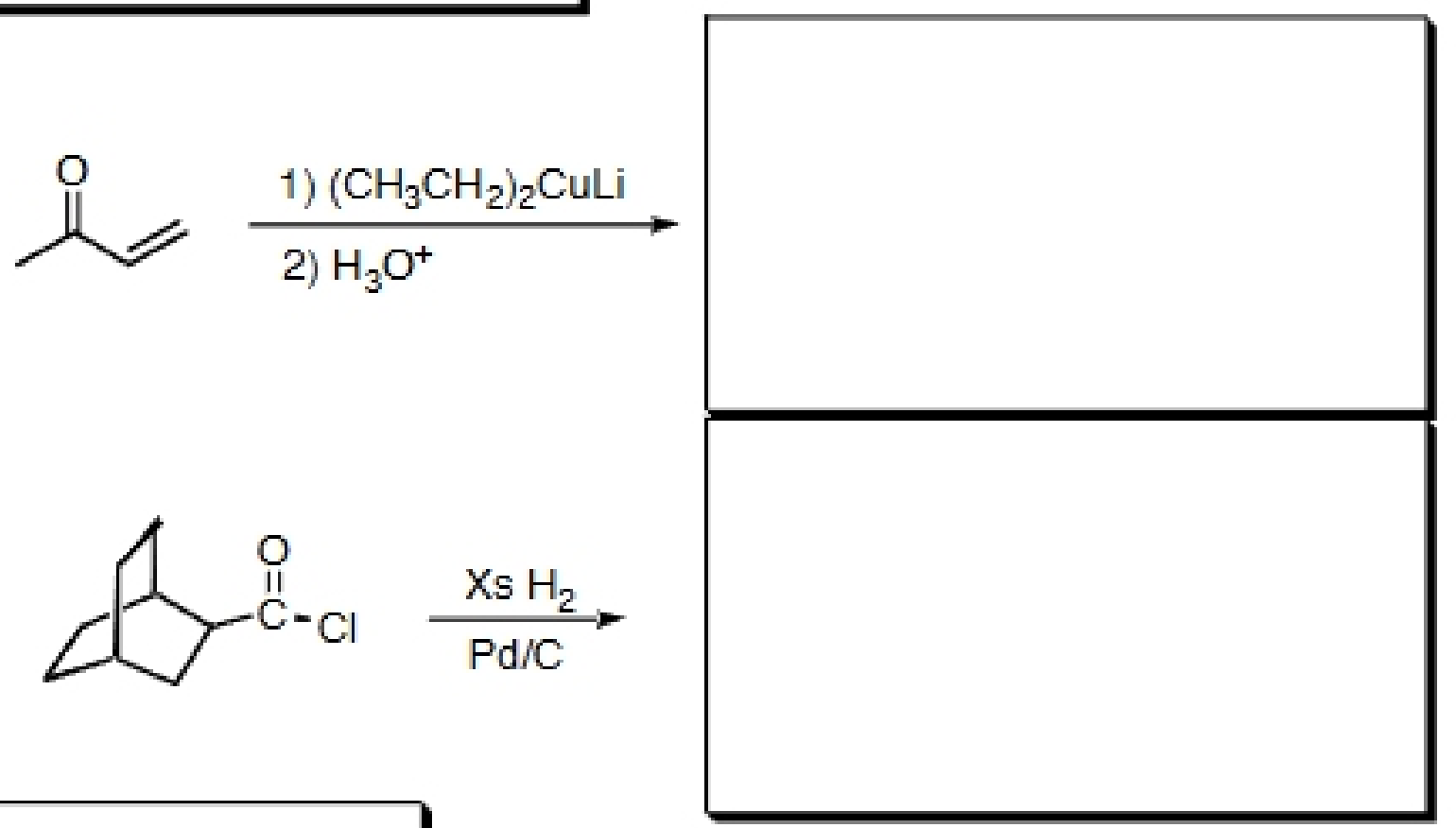

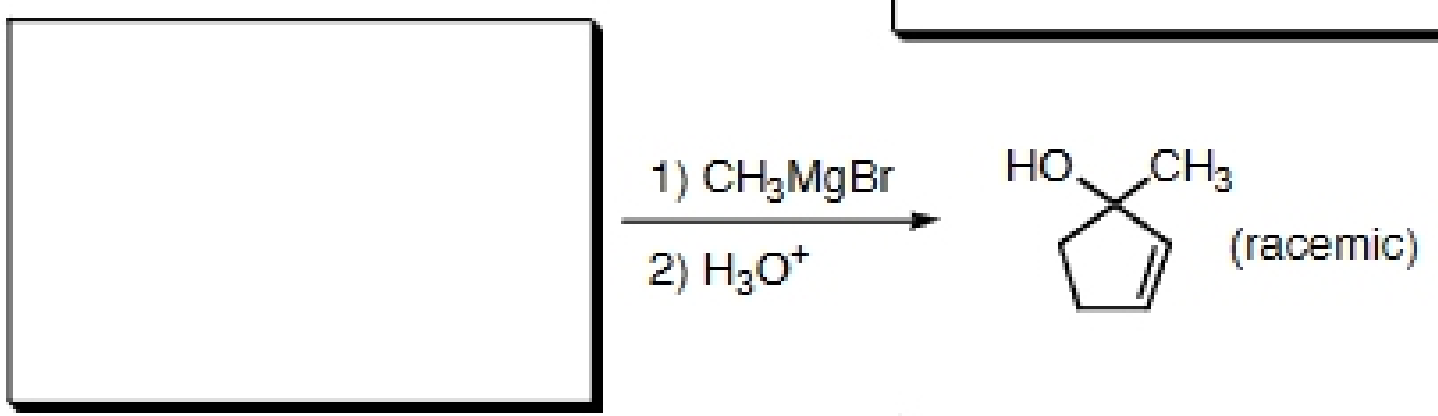

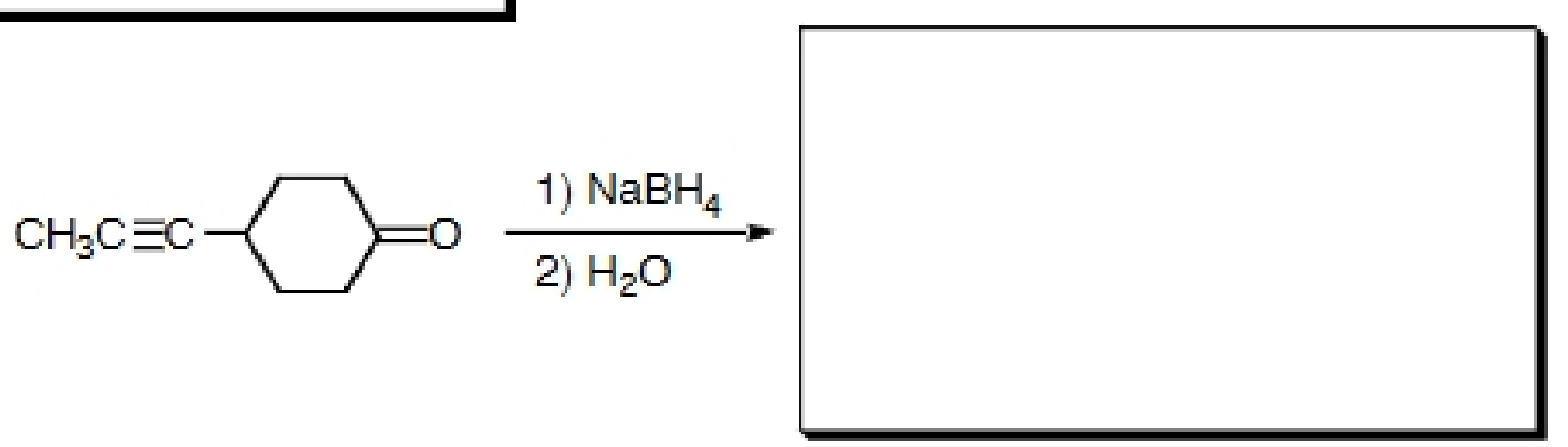

Provide the missing product(s) or starting material(s).

2.

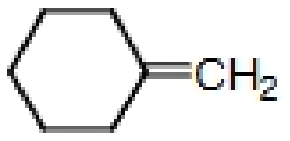

Prepare the following alkene using alkyl halides with six carbons or less as the sole source of carbon atoms in the product:

3. Which enantiomer is formed when a phenyl Grignard reagent attacks the *Re* face of 2-butanone?

4.

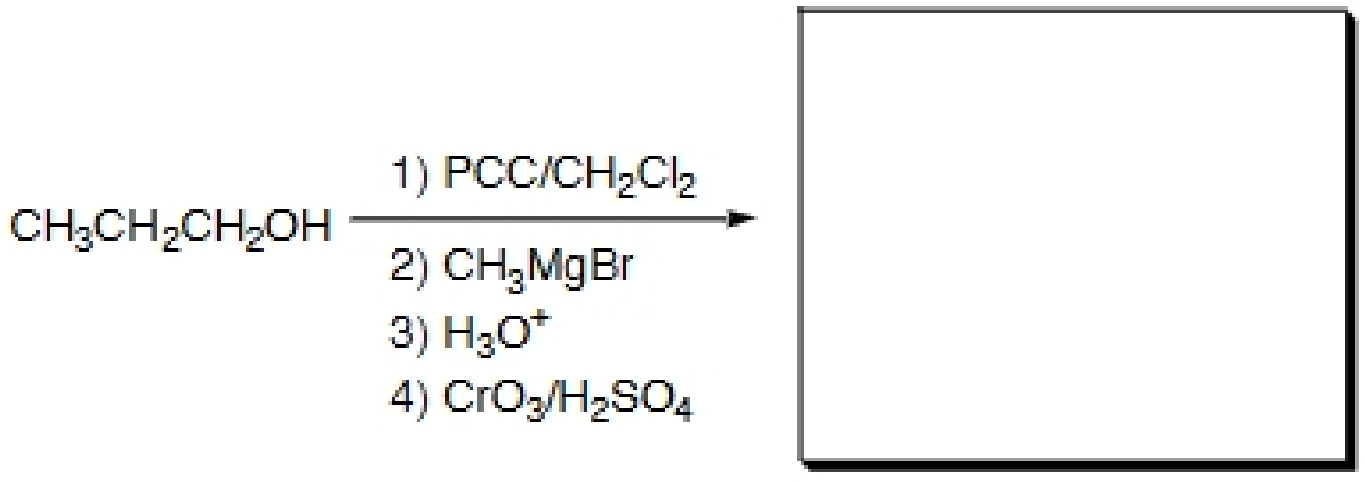

Draw the product of the following reaction series: